Area of 2D shapes Practice Worksheet

Number _____ Name _____ Period _____

Find the area and circumference of the following circles:

1.

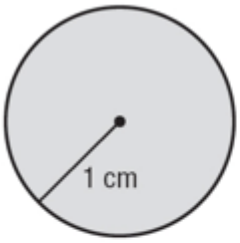

2.

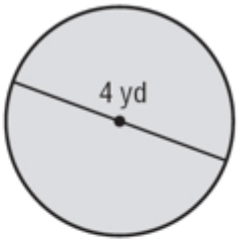

3.

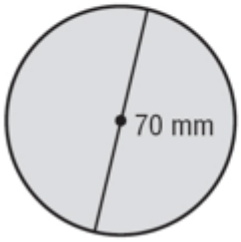

4.

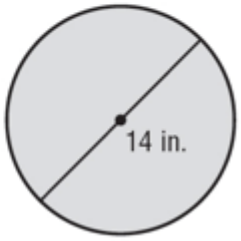

Find the area of each shape.

1.

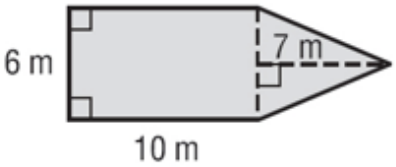

2.

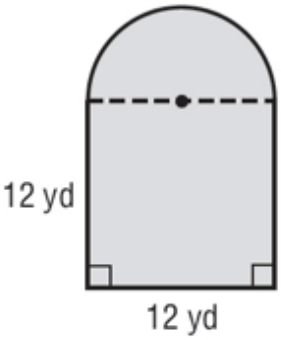